CIL MT

Previous Year Paper
Mechanical - 2020

Test Prime

ALL EXAMS, ONE SUBSCRIPTION

70,000+ Mock Tests

Personalised Report Card

Unlimited Re-Attempt

600+ Exam Covered

Previous Year Papers

500% Refund

IBPS

NABARD

INDIAN RAILWAYS

ATTEMPT FREE MOCK NOW

Coal India Limited 27th Feb 2020

Participant ID	
Participant Name	
Test Center Name	Indraprastha Public School
Test Date	27/02/2020
Test Time	12:30 PM - 3:30 PM
Subject	Mechanical

Section : **General Knowledge and Awareness**

Q.1 Which country has opted out itself from the (Regional Comprehensive Economic Partnership) RCEP agreement?

Ans
- ✔ A. India
- ✘ B. Thailand
- ✘ C. Malaysia
- ✘ D. Laos

Question ID : **59445917413**
Status : **Answered**
Chosen Option : **1**

Q.2 When was Zamindari Association established in India?

Ans
- ✔ A. 1838
- ✘ B. 1834
- ✘ C. 1890
- ✘ D. 1876

Question ID : **59445917405**
Status : **Answered**
Chosen Option : **3**

Q.3 When was the National Institution for Transforming India (NITI) Aayog was formed?

Ans
- ✘ A. 2008
- ✔ B. 2015
- ✘ C. 2013
- ✘ D. 2010

Question ID : **59445917408**
Status : **Answered**
Chosen Option : **1**

Adda247 GET IT ON Google Play

Q.4 Which of the following gas is used for making the Soda Water?

Ans
- ✗ A. Nitrogen
- ✓ B. Carbon Dioxide
- ✗ C. Helium
- ✗ D. Hydrogen

Question ID : **59445917396**
Status : **Answered**
Chosen Option : **2**

Q.5 RBI has increased the household income limits for borrowers of Non-Banking Financial Companies (NBFC) - Microfinance Institutions (MFI) from 1 lakh to _____ for the rural areas.

Ans
- ✓ A. Rs.1.25 lakh
- ✗ B. Rs.1.50 lakh
- ✗ C. Rs.1.70 lakh
- ✗ D. Rs. 2.5 lakh

Question ID : **59445917409**
Status : **Answered**
Chosen Option : **2**

Q.6 Art of cultivation of forest trees is called _____.

Ans
- ✗ A. Sericulture
- ✓ B. Siviculture
- ✗ C. Viniculture
- ✗ D. Horticulture

Question ID : **59445917415**
Status : **Answered**
Chosen Option : **1**

Q.7 Where is the Kakarapar Atomic Power Plant is located?

Ans
- ✓ A. Gujrat
- ✗ B. Maharashtra
- ✗ C. Karnataka
- ✗ D. Tamil Nadu

Question ID : **59445917398**
Status : **Answered**
Chosen Option : **3**

Adda247 GET IT ON Google Play

Q.8 With which of the following crop production Yellow Revolution is related?

Ans
- ✔ A. Oilseeds
- ✘ B. Potatoes
- ✘ C. Wheat
- ✘ D. Jute

Question ID : **59445917407**
Status : **Answered**
Chosen Option : **3**

Q.9 Baiju Dharmajan is famous for which of the musical instrument?

Ans
- ✘ A. Sarod
- ✔ B. Guitar
- ✘ C. Sitar
- ✘ D. Flute

Question ID : **59445917402**
Status : **Answered**
Chosen Option : **4**

Q.10 Competition Act 2002 is the replacement of which of the following Act?

Ans
- ✘ A. Companies Act
- ✘ B. Consumer Protection Act
- ✘ C. SEZ Act
- ✔ D. MRTP Act

Question ID : **59445917417**
Status : **Answered**
Chosen Option : **1**

Q.11 According to Article 81, of Indian Constitution what is the maximum strength of members of Parliament in the Lok Sabha?

Ans
- ✘ A. 530
- ✘ B. 510
- ✘ C. 532
- ✔ D. 552

Question ID : **59445917410**
Status : **Answered**
Chosen Option : **3**

Adda247

Adda247 GET IT ON Google Play

Q.12 Which of the following is the largest irrigation canal in India?

Ans
- ✗ A. Kakatiya Canal
- ✓ B. Indira Gandhi Canal
- ✗ C. Sharda Canal
- ✗ D. Buckingham Canal

Question ID : **59445917416**
Status : **Answered**
Chosen Option : **1**

Q.13 When was the Morley-Minto Reforms' Indian Council Act passed?

Ans
- ✓ A. 1909
- ✗ B. 1912
- ✗ C. 1906
- ✗ D. 1923

Question ID : **59445917404**
Status : **Answered**
Chosen Option : **2**

Q.14 Bhand Pather is the traditional theatre form of which of the following states?

Ans
- ✗ A. Sikkim
- ✓ B. Kashmir
- ✗ C. Madhya Pradesh
- ✗ D. Haryana

Question ID : **59445917403**
Status : **Answered**
Chosen Option : **1**

Q.15 First education satellite launched by ISRO is _____.

Ans
- ✗ A. Rohini
- ✗ B. INSAT
- ✓ C. EDUSAT
- ✗ D. PARAM

Question ID : **59445917399**
Status : **Answered**
Chosen Option : **1**

Adda247

Q.16 Which of the following is India's first web repository launched by The National Environmental Engineering Research Institute (NEERI) along with CSIR (Council of Scientific Industrial Research)?

Ans
A. NAP
B. CAMPA
C. IndAIR
D. IWMP

Question ID : **59445917397**
Status : **Answered**
Chosen Option : **2**

Q.17 _____ Language is also called programming language.

Ans
A. Low Level
B. Operator
C. High Level
D. Machine

Question ID : **59445917419**
Status : **Answered**
Chosen Option : **3**

Q.18 Which of the following country is the largest producer of gold in the world?

Ans
A. Chile
B. Qatar
C. Brazil
D. China

Question ID : **59445917406**
Status : **Answered**
Chosen Option : **4**

Q.19 The pioneers known for inventing microchip technology are Jack Kilby and _____.

Ans
A. Jacob Berzelius
B. Tim Leatherman
C. Robert Noyce
D. Charles Lamprey

Question ID : **59445917420**
Status : **Answered**
Chosen Option : **1**

Adda247 GET IT ON Google Play

Q.20 Who can appoint the Chief Election Commissioner of India?

Ans
- ✗ A. Vice-President
- ✗ B. Prime Minister
- ✗ C. Chief Justice of India
- ✓ D. President

Question ID : **59445917411**
Status : **Answered**
Chosen Option : **3**

Q.21 In which of the following country 19th Asian Games will be held?

Ans
- ✗ A. Nepal
- ✓ B. China
- ✗ C. India
- ✗ D. Thailand

Question ID : **59445917400**
Status : **Answered**
Chosen Option : **2**

Q.22 What is name of the former Chief Election Commissioner of India, who has passed away recently?

Ans
- ✗ A. Somnath Chatterjee
- ✗ B. M Karunanidhi
- ✓ C. T N Iyer Seshan
- ✗ D. RK Dhawan

Question ID : **59445917414**
Status : **Answered**
Chosen Option : **4**

Q.23 Who among the following is nominated as UNHCR Goodwill Ambassador for Pakistan?

Ans
- ✓ A. Mahira Khan
- ✗ B. Rima
- ✗ C. Humayun Saeed
- ✗ D. Faisal Qureshi

Question ID : **59445917412**
Status : **Answered**
Chosen Option : **1**

Adda247

Q.24 Who among the following has won his 22nd World Billiards Title 2019?

Ans
✔ A. Pankaj Advani
✘ B. Sourav Kothari
✘ C. Geet Sethi
✘ D. Aditya Mehta

Question ID : **59445917401**
Status : **Answered**
Chosen Option : **2**

Q.25 In which year The Life Insurance sector and Life Insurance Corporation of India was nationalized?

Ans
✘ A. 1906
✘ B. 1971
✔ C. 1956
✘ D. 1978

Question ID : **59445917418**
Status : **Answered**
Chosen Option : **2**

Section : **Numerical Ability**

Q.1 Sum of first 10 terms of a GP is equal to the sum of the first 12 terms in the same GP. Sum of the first 15 terms is 31, what is the third term in the GP?

Ans
✘ A. -21
✔ B. 31
✘ C. 0
✘ D. -31

Question ID : **59445917495**
Status : **Answered**
Chosen Option : **2**

Q.2 Alloy A contains copper and zinc in the ratio 4 : 5 and alloy B contains copper and zinc in the ratio 7 : 2. A and B are taken in the ratio 7 : 4 and melted to form a new alloy. The percentage of zinc in the new alloy is closest to: (correct to two decimal places)

Ans
✔ A. 43.43%
✘ B. 47.5%
✘ C. 45.25%
✘ D. 47.79%

Question ID : **59445917485**
Status : **Answered**
Chosen Option : **2**

Adda247 GET IT ON Google Play

Q.3 **A number reduced by 33% becomes 335. What percent should it be increased so that it becomes 950?**

Ans

✗ A. 95%

✓ B. 90%

✗ C. 100%

✗ D. 85%

Question ID : **59445917476**
Status : **Answered**
Chosen Option : **2**

Q.4 If $x^4 + x^2y^2 + y^4 = 37$ and $x^2 - xy + y^2 = 5$, then what is the value of xy?

Ans

✗ A. 0

✗ B. -1

✓ C. 1.2

✗ D. -1.2

Question ID : **59445917493**
Status : **Answered**
Chosen Option : **4**

Q.5 **Twenty five litres of 60% concentration of acid solution is added to 35 litres of 80% concentration of acid solution. What is the concentration of acid in the new solution? (correct to one decimal places)**

Ans

✗ A. 62.5%

✓ B. 71.7%

✗ C. 60.7%

✗ D. 55.7%

Question ID : **59445917484**
Status : **Answered**
Chosen Option : **1**

Q.6 **A person sold two articles for Rs. 1936 each. On one he gained 28% and on other he lost 12%. What is his overall gain or loss percent, correct to one decimal place?**

Ans

✗ A. 4.3% loss

✗ B. 5% loss

✓ C. 4.3% gain

✗ D. 5% gain

Question ID : **59445917477**
Status : **Answered**
Chosen Option : **4**

Adda247 GET IT ON Google Play

Q.7 If a six-digit number $3x7z8y$ is divisible by 7, 11, 13, then the average value of x, y, z is:

Ans
- ✔ A. 6
- ✘ B. 8
- ✘ C. 7
- ✘ D. 9

Question ID : **59445917471**
Status : **Answered**
Chosen Option : **1**

Q.8 The average of 17 numbers is 48. The average of first 9 numbers is 45 and average of next 9 numbers is 52. If 9th number is excluded, then the 60% of the average of the remaining number is:

Ans
- ✔ A. 28.4625
- ✘ B. 24.4375
- ✘ C. 29.5225
- ✘ D. 28.5135

Question ID : **59445917474**
Status : **Answered**
Chosen Option : **4**

Q.9 The fourth term of an arithmetic progression is 6. Then the sum of first seven terms is:

Ans
- ✘ A. 44
- ✘ B. 35
- ✔ C. 42
- ✘ D. 46

Question ID : **59445917494**
Status : **Answered**
Chosen Option : **3**

Q.10 In a class of 50 students, the girls are 76%. The average weight of boys is 62 kg and that of girls is 58 kg. What is the average weight (in kg) of whole class?

Ans
- ✘ A. 61.56
- ✘ B. 60.24
- ✔ C. 58.96
- ✘ D. 61.45

Question ID : **59445917473**
Status : **Answered**
Chosen Option : **3**

Adda247 GET IT ON Google Play

Q.11 **A can do a certain work in 12 days, B alone can do the same work in 16 days. A and B undertook to complete it in Rs. 8000. With the help of C, they completed the work in 6 days. How much money (in Rs.) be paid to B?**

Ans

✗ A. 4000

✓ B. 3000

✗ C. 2000

✗ D. 1000

Question ID : **59445917489**
Status : **Answered**
Chosen Option : **2**

Q.12 A sum of Rs. 21500 was lent partly at 4% p.a. and remaining at 6% p.a. simple interest. The total interest received after $3\frac{1}{2}$ years is Rs. 3521. The sum (in Rs.) lent at 6% p.a. is:

Ans

✗ A. 8000

✗ B. 7550

✗ C. 7700

✓ D. 7300

Question ID : **59445917483**
Status : **Answered**
Chosen Option : **2**

Q.13 If $x = \frac{\sqrt{5}-\sqrt{3}}{\sqrt{5}+\sqrt{3}}$ and y is reciprocal of x, then what is the value of $\sqrt{(x^3+y^3)}$?

Ans

✗ A. $3\sqrt{132}$

✗ B. $5\sqrt{132}$

✗ C. $\sqrt{132}$

✓ D. $2\sqrt{132}$

Question ID : **59445917480**
Status : **Answered**
Chosen Option : **4**

Q.14 **If A's income is 60% more of B's income and B's income is 40% less than C's income, then by what percent is C's income more than B's income? (Correct to one decimal place)**

Ans

✗ A. 77.6

✓ B. 66.7

✗ C. 62.4

✗ D. 67.8

Question ID : **59445917475**
Status : **Answered**
Chosen Option : **2**

Adda247 GET IT ON Google Play

Q.15 A man standing in a point C of a ground. He observes a flying an aero-plane in the east at an angle of elevation of 30° and after 30 seconds, he observes the same aero-plane in the west at an angle of elevation of 60°. If the aero-plane flies all along in a straight line at a height of $480\sqrt{3}\ m$, then its speed in km/h is:

Ans
- ✗ A. 247.8
- ✗ B. 257.5
- ✓ C. 230.4
- ✗ D. 249.8

Question ID : **59445917491**
Status : **Answered**
Chosen Option : **2**

Q.16 $0.\overline{32} + 0.5\overline{48} - 0.1\overline{9}$ is equal to :

Ans
- ✓ A. $0.6\overline{71}$
- ✗ B. $0.6\overline{79}$
- ✗ C. $0.6\overline{17}$
- ✗ D. $0.6\overline{51}$

Question ID : **59445917472**
Status : **Answered**
Chosen Option : **2**

Q.17 **A bus passes two bridges of length 500 m and 325 m in 90 seconds and 60 seconds respectively. The length (in m) of the bus is**

Ans
- ✓ A. 25
- ✗ B. 27
- ✗ C. 22
- ✗ D. 30

Question ID : **59445917487**
Status : **Answered**
Chosen Option : **1**

Q.18 **A covers a certain distance at a certain speed. If he covers one- third of the distance in three time then the ratio of this speed to the original speed is:**

Ans
- ✗ A. 1:4
- ✓ B. 1:9
- ✗ C. 4:5
- ✗ D. 9:1

Question ID : **59445917486**
Status : **Answered**
Chosen Option : **2**

Adda247 GET IT ON Google Play

Q.19 **A woman distributed her savings between her daughters A, B, C and D in the ratio 6 : 7 : 9 : 16. If A gives Rs. 600 from his share to C, the ratio of shares of A, B, C and D becomes 1 : 4 : 2 : 5. What is the average of sum of shares (in Rs.) of A, C and B, in the beginning?**

Ans

✗ A. 4550

✗ B. 4150

✓ C. 4400

✗ D. 5100

Question ID : **59445917479**
Status : **Answered**
Chosen Option : **3**

Q.20 A and B can do a work in 21 days, A is $\frac{7}{4}$ times as efficient as B. In how many days, A alone can complete the $\frac{100}{3}\%$ of the work?

Ans

✗ A. 13

✗ B. 22

✓ C. 11

✗ D. 17

Question ID : **59445917488**
Status : **Answered**
Chosen Option : **3**

Q.21 **A person marks his goods 40% above the cost price. He sold 30% of goods at marked price, 60% of the remaining at a discount of 20% and remaining at 40% discount .What is 60% of his overall gain percent?**

Ans

✗ A. 13.15%

✗ B. 15.18%

✗ C. 17.14%

✓ D. 10.56%

Question ID : **59445917478**
Status : **Answered**
Chosen Option : **2**

Q.22 **A 18 m long ladder (whose foot is on the ground) leans against a wall making an angle of 60° with the wall. What is the height (in m) of the point where the ladder touches the wall from the ground?**

Ans

✗ A. $9\sqrt{3}$

✗ B. $\frac{9\sqrt{3}}{2}$

✗ C. $9\sqrt{2}$

✓ D. 9

Question ID : **59445917490**
Status : **Answered**
Chosen Option : **4**

Adda247 GET IT ON Google Play

Q.23 If $x^4 - 62x^2 + 1 = 0$, then a value of $x^3 + x^{-3}$ can be:

Ans
- ✗ A. 389
- ✓ B. 488
- ✗ C. 498
- ✗ D. 320

Question ID : **59445917492**
Status : **Answered**
Chosen Option : **2**

Q.24 If $\sqrt{12 - 2\sqrt{35}} + \sqrt{8 + 2\sqrt{15}} = \sqrt{a} + \sqrt{b}$, where a and b are positive integers, then the value of $b - a$ is closest to:

Ans
- ✗ A. 5
- ✗ B. 3
- ✗ C. 2
- ✓ D. 4

Question ID : **59445917481**
Status : **Answered**
Chosen Option : **2**

Q.25 A person invested a sum of Rs. 9000 at $r\%$ per annum at simple interest and a sum of Rs. 13500 at $(r-4)\%$ at simple interest. If total interest earned on both the investments for 5 years is Rs. 9337.50, then the rate of interest on the first investment is:

Ans
- ✗ A. 10.2%
- ✗ B. 10%
- ✓ C. 10.7%
- ✗ D. 9.5%

Question ID : **59445917482**
Status : **Answered**
Chosen Option : **2**

Section : **Reasoning**

Q.1 **There are five friends, P, Q, R, S and T. P says to Q, "If you give me Rs 300, you will have as many as I have at this moment. If S takes Rs 500 from you, he will have as much money as T has now. P and R together has twice much money as T has. Q and S combined have same amount of money as P and R combined. If together they have Rs 15000, How much money R has?**

Ans
- ✓ A. Rs. 2800
- ✗ B. Rs. 2000
- ✗ C. Rs. 3200
- ✗ D. Rs. 3000

Question ID : **59445917559**
Status : **Answered**
Chosen Option : **2**

Adda247 GET IT ON Google Play

Q.2 **If in a certain code, 'HOTEL' is written as 'GINPSUDFKM', How will BUTLER be written as in that language?**

Ans

✗ A. CDTVSUKMDFQS

✗ B. ACTVSUKMDFPS

✗ C. ACSVSUKMDFQS

✓ D. ACTVSUKMDFQS

Question ID : **59445917563**
Status : **Answered**
Chosen Option : **4**

Q.3 **Four groups of numbers are given out of which the numbers in three groups bear a certain common relationship. Choose the group in which the numbers are differently related.**

Ans

✓ A. 13 : 78 : 144

✗ B. 18 : 108 : 216

✗ C. 24 : 144 : 288

✗ D. 16 : 96 : 192

Question ID : **59445917570**
Status : **Answered**
Chosen Option : **1**

Q.4 Which of the answer figures is the exact mirror image of the given problem figure when the mirror is held at the right side?

JYRS73@92KL

Ans

✓ A. 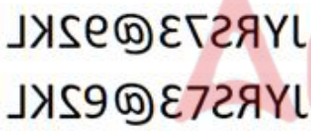

✗ B. 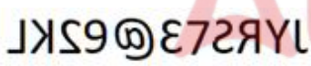

✗ C. 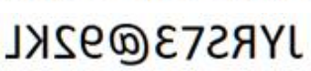

✗ D. 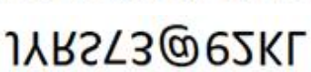

Question ID : **59445917550**
Status : **Answered**
Chosen Option : **1**

Q.5 **Seven friends, A, E, I, O, U, X and Z are sitting around a round table facing towards the center. A is neighbor of E and I. O is not neighbour of I and Z who is second to the left of O and has U and X as neighbours?**
Who is between A and O?

Ans

✓ A. E

✗ B. U

✗ C. I

✗ D. X

Question ID : **59445917552**
Status : **Answered**
Chosen Option : **1**

Adda247 GET IT ON Google Play

Q.6 **In a certain code language, 'GUAVA' is written as '21-7-1-6-1' then how will 'APRICOT' ' be written in the same code language?**

Ans

✗ A. 1-12-10-19-25-4-21

✗ B. 1-16-10-3-25-13-8

✗ C. 1-12-19-3-4-13-8

✓ D. 1-12-10-3-25-4-8

Question ID : **59445917564**
Status : **Answered**
Chosen Option : **3**

Q.7

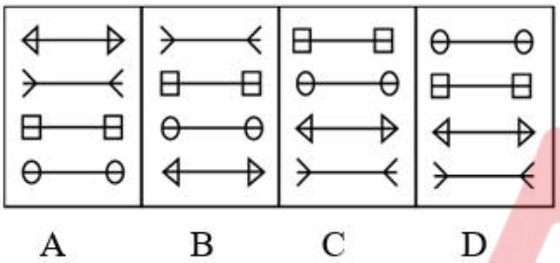

Select the figure which is different from the other three alternatives.

Ans

✓ A. D

✗ B. C

✗ C. B

✗ D. A

Question ID : **59445917558**
Status : **Answered**
Chosen Option : **1**

Adda247

Q.8 Following are the criteria for the selection of Civil Engineers in an organization:
The candidate must -
(i) have a B.E. or B. Tech from a recognized university with minimum 65% marks.
(ii) have secured at least 50 % marks in the selection test.
(iii) have secured at least 55% marks in the interview.
(iv) not be less than 22 years and not more than 27 years of age as on 1.10. 2019.
In case of a candidate who satisfies all other criteria except:
a) At (i) above but has more than 2years experience, the case may be referred to the General Manager, Recruitment.
b) At (ii) above but have secured 75% and above marks in the selection interview, the case may be referred to the Sr,V.P. HR.

Based on the above criteria and conditions, analyze and decide which of the following course of action should be taken for the candidate whose description is provided below. Please note that you are not to assume anything other than the given information.

Amita Sachdeva, born on 20th October, 1992 secured 55% marks in BE final year She got 60% marks in both selection test and interview.

Ans
A. The candidate is to be selected.
B. The case is to be referred to the General Manager, Recruitment.
C. The candidate is not to be selected.
D. The case is to be referred to the Sr.V.P. HR

Question ID : **59445917554**
Status : **Answered**
Chosen Option : **3**

Q.9

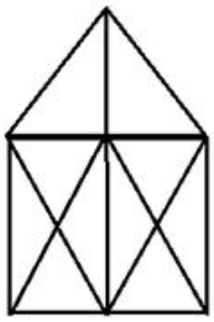

How many triangles are there in the given figure?

Ans
A. 23
B. 17
C. 25
D. 18

Question ID : **59445917555**
Status : **Answered**
Chosen Option : **1**

Adda247 GET IT ON Google Play

Q.10 A statement is given followed by two courses of actions I and II. You have to assume everything in the statement to be true, then decide which of the suggested given courses of action logically follows for pursuing.

Statement: There has been alarming drop in the ground water level across the major cities of the country.

Courses of action:
I. The government should create awareness among the citizens through mass media to stop the wastage of water.
II. The governmental and non-governmental agencies should take immediate steps to recharge the ground water like rain water harvesting.

Ans
A. Neither I nor II follows.
B. Only II follows.
C. Both I or II follow.
D. Only I follows.

Question ID : **59445917553**
Status : **Answered**
Chosen Option : **2**

Adda247

Q.11

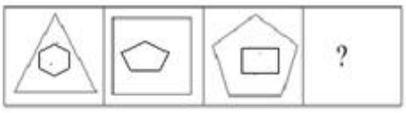

Select the figure that will come next in the following figure series.

Ans

✔ A.

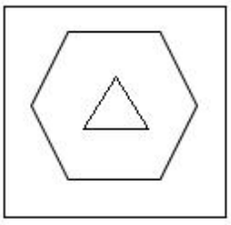

✘ B.

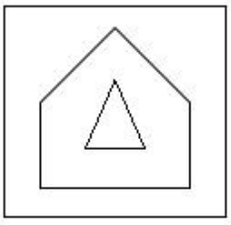

✘ C.

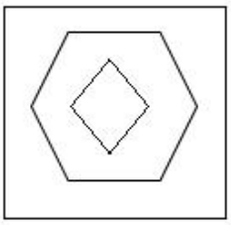

✘ D.

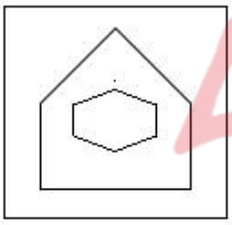

Question ID : **59445917561**
Status : **Answered**
Chosen Option : **1**

Q.12 A + B means 'A is the father of B'; A - B means 'A is the wife of B', A × B means 'A is son of B', A ÷ B means 'A is the daughter of B'. If W × Z+Y ÷ X, then how is X related to W?

Ans

✘ A. Son in law

✘ B. Daughter in law

✘ C. Mother in law

✔ D. Mother

Question ID : **59445917557**
Status : **Answered**
Chosen Option : **4**

Q.13 Which number will replace the question mark (?) in the following series?

7, 17, 41, 85, _____, 257

Ans
A. 147
B. 145
C. 150
D. 155

Question ID : **59445917560**
Status : **Answered**
Chosen Option : **2**

Q.14 Some equations are solved on the basis of a certain system. Find the correct answer for the given equations on that basis:-

5 × 7 × 4 = 53
7 × 5 × 8 = 67
8 × 3 × 6 = ?

Ans
A. 77
B. 73
C. 87
D. 67

Question ID : **59445917569**
Status : **Answered**
Chosen Option : **3**

Q.15 Select the pair of words from the given options that shares a similar relationship as the given pair.

Robust : Weak

Ans
A. Refuse : Accept
B. Vacant : Empty
C. Alien : Foreigner
D. Kind : Gentle

Question ID : **59445917548**
Status : **Answered**
Chosen Option : **4**

Q.16 Rehan is younger than Hrithik but elder than Jayant and Parikshit who are elder than Avnish. Rohit is elder than Mayank but younger than Avnish. Who is the youngest of them all?

Ans
A. Avnish
B. Mayank
C. Hrithik
D. Rohit

Question ID : **59445917567**
Status : **Answered**
Chosen Option : **4**

Q.17 Two statements are given followed by two conclusions I and II. You have to consider these statements to be true, even if they seem at variance from commonly known facts. Decide which of the given conclusions logically follow/s from the given statement.

Statements:
A. Some dentists are surgeons.
B. No surgeon is an amateur.

Conclusions:
I. Some amateurs are surgeons.
II. All surgeons are dentists.

Ans
✔ A. Neither conclusion I nor II follows.
✘ B. Only conclusion II follows.
✘ C. Either conclusion I or II follows.
✘ D. Only conclusion I follows.

Question ID : **59445917566**
Status : **Answered**
Chosen Option : **2**

Q.18 Select the option that is related to the fourth term in the same way as the first term is related to the second term.

POP : KLU :: FMO : _____

Ans
✘ A. KNU
✘ B. KNT
✔ C. ANT
✘ D. AMU

Question ID : **59445917547**
Status : **Answered**
Chosen Option : **3**

Q.19 A group of letters are numbered from 1 to 8. Four options given below depict combinations of these numbers. Select that combination of numbers so that letters arranged accordingly form a meaningful word.

1 2 3 4 5 6 7 8
R N S I P D E I

Ans
✘ A. 4, 2, 3, 5, 8, 1,6, 7
✘ B. 7, 3, 2, 5, 8, 1, 4, 6
✔ C. 4, 2, 3, 5, 8, 1, 7, 6
✘ D. 3, 5, 4, 7, 1, 6, 2, 8

Question ID : **59445917565**
Status : **Answered**
Chosen Option : **2**

Adda247 GET IT ON Google Play

Q.20 **Select the option that is related to the fourth term in the same way as the first term is related to the second term.**

Theatre : Actor :: Laboratory : ?

Ans

✗ A. Astronomer

✓ B. Scientist

✗ C. Lab-coat

✗ D. Microscope

Question ID : **59445917546**
Status : **Answered**
Chosen Option : **2**

Q.21 **Three of the following four letter-clusters are alike in a certain way and one is different. Pick the odd one out.**

Ans

✗ A. IKE - PNT

✓ B. FMS - VOI

✗ C. GTL - REM

✗ D. ROQ - GJH

Question ID : **59445917549**
Status : **Answered**
Chosen Option : **2**

Adda247

Q.22

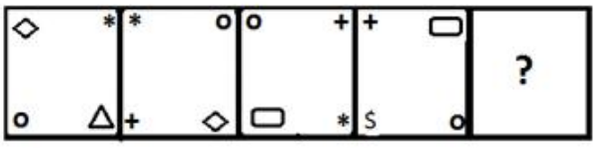

Select the figure that will come next in the following figure series.

Ans

A. 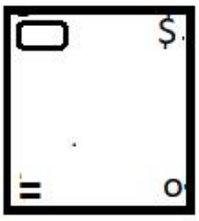

B. 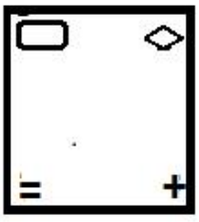

C. 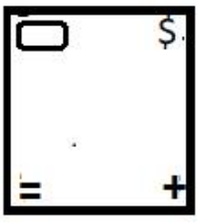

D. 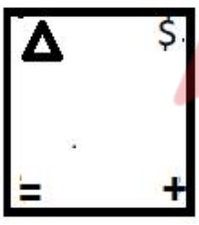

Question ID : **59445917562**
Status : **Answered**
Chosen Option : **3**

Q.23 **Jigyasa is seven ranks ahead of Shekhar in a class of forty students. If Shekhar is 16th from the last, what is Jigyasa's rank from the top?**

Ans
A. 18th
B. 17th
C. 15th
D. 16th

Question ID : **59445917551**
Status : **Answered**
Chosen Option : **1**

Q.24 Choose the Venn diagram from the given options which represents the correct relationship amongst the following classes:

Crocodiles, Lizards, Reptiles

Ans

A. 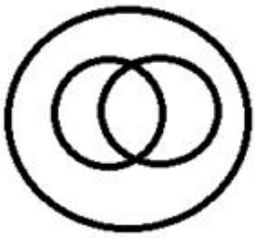

B. 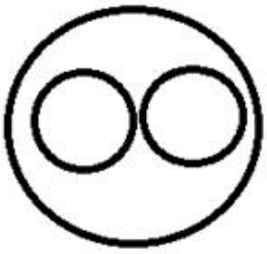

C. 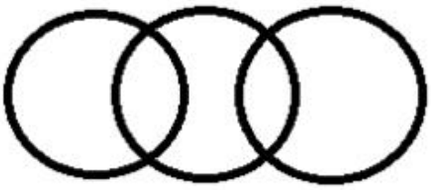

D. 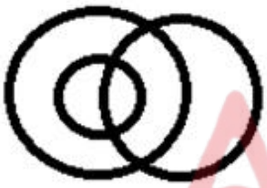

Question ID : **59445917568**
Status : **Answered**
Chosen Option : **2**

Q.25 If 'L' is the brother of 'O', 'O' is the son of 'K', and 'M' is the father of 'L', then how is 'K' related to 'L'?

Ans

A. Husband

B. Sister

C. Mother

D. Brother

Question ID : **59445917556**
Status : **Answered**
Chosen Option : **3**

Section : **General English**

Adda247 GET IT ON Google Play

Q.1 **Identify the part of the sentence which contains an error.**

Hostility/ between the rival groups/ have increased/ since the last elections.

Ans
- ✗ A. since the last elections
- ✓ B. have increased
- ✗ C. between the rival groups
- ✗ D. Hostility

Question ID : **59445917617**
Status : **Answered**
Chosen Option : **1**

Q.2 **Choose the correct structure to complete the sentence.**

Friendship built on business is _____ business based on friendship.

Ans
- ✗ A. best than
- ✓ B. better than
- ✗ C. the best
- ✗ D. the better than

Question ID : **59445917630**
Status : **Answered**
Chosen Option : **2**

Q.3 **Put the jumbled words in the correct order to form a meaningful sentence.**

her / told / exercise / examination / to / regularly / the / her / physician / after

Ans
- ✗ A. After examination, her physician told to her the exercise regularly.
- ✓ B. After the examination, her physician told her to exercise regularly.
- ✗ C. After her examination, the physician told to her to exercise regularly.
- ✗ D. After her examination, the physician told to exercise regularly to her.

Question ID : **59445917634**
Status : **Answered**
Chosen Option : **3**

Q.4 **Choose the correct spelling from the options given.**

Ans
- ✗ A. profesional
- ✗ B. profetional
- ✓ C. professional
- ✗ D. prafesional

Question ID : **59445917627**
Status : **Answered**
Chosen Option : **3**

Adda247 GET IT ON Google Play

Q.5 **Choose the word that means the opposite of the highlighted word in the sentence.**

The programme was not organized properly and confusion seemed inevitable.

Ans
- ✔ A. uncertain
- ✘ B. sufficient
- ✘ C. permanent
- ✘ D. appropriate

Question ID : **59445917625**
Status : **Answered**
Chosen Option : **2**

Q.6 **Choose the word that best replaces the words highlighted in the sentence.**

The terrorists targeted the assembly of worshippers on a holy day to cause maximum damage.

Ans
- ✔ A. congregation
- ✘ B. crowd
- ✘ C. gathering
- ✘ D. colleagues

Question ID : **59445917621**
Status : **Answered**
Chosen Option : **1**

Q.7 **Choose the correct word(s) to fill in the blank.**

It was my sister's birthday and all ____ us ____ the family wanted to buy a gift _____ her.

Ans
- ✘ A. from; from; for
- ✘ B. of; from; to
- ✘ C. of; in; to
- ✔ D. of; in; for

Question ID : **59445917618**
Status : **Answered**
Chosen Option : **4**

Q.8 **Complete the sentence with the appropriate word.**

Our family has been _____ the details for buying our own house.

Ans
- ✘ A. applying
- ✘ B. thinking
- ✘ C. stating
- ✔ D. considering

Question ID : **59445917632**
Status : **Answered**
Chosen Option : **1**

Adda247 GET IT ON Google Play

Q.9 Choose the correct order of sentences to form a meaningful paragraph.

Ans

✗ A. On their return he was coached by private tutors until he was twelve.
While he was still an infant, Henry James was taken abroad by his parents for a year.
At that time, he was taken to France and Germany to spend three years there.
He spent those years absorbing the culture of those people.

✓ B. While he was still an infant, Henry James was taken abroad by his parents for a year.
On their return he was coached by private tutors until he was twelve.
At that time, he was taken to France and Germany to spend three years there.
He spent those years absorbing the culture of those people.

✗ C. He spent those years absorbing the culture of those people.
On their return he was coached by private tutors until he was twelve.
At that time, he was taken to France and Germany to spend three years there.
While he was still an infant, Henry James was taken abroad by his parents for a year.

✗ D. While he was still an infant, Henry James was taken abroad by his parents for a year.
At that time, he was taken to France and Germany to spend three years there.
On their return he was coached by private tutors until he was twelve.
He spent those years absorbing the culture of those people.

Question ID : **59445917635**
Status : **Answered**
Chosen Option : **2**

Q.10 Choose the word that means the opposite of the highlighted word in the sentence.

The leading English newspapers are known for their comprehensive coverage of news.

Ans

✗ A. indifferent

✗ B. difficult

✗ C. impossible

✓ D. inadequate

Adda247

Question ID : **59445917624**
Status : **Answered**
Chosen Option : **1**

Q.11 Choose the correct words to fill in the blanks.

One ____ the two elevators ____ the building has been _____ repair _____ nearly two weeks.

Ans

✗ A. of; from; under; since

✗ B. in; in; in; for

✗ C. among; from; in; for

✓ D. of; in; under; for

Question ID : **59445917619**
Status : **Answered**
Chosen Option : **4**

Adda247 GET IT ON Google Play

Q.12 **Choose the word that roughly means the same as the word highlighted in the sentence.**

The committee's decision to fund the project was agreed upon by everyone in the committee.

Ans
- ✔ A. unanimous
- ✘ B. divisive
- ✘ C. decided
- ✘ D. comprehensive

Question ID : **59445917622**
Status : **Answered**
Chosen Option : **1**

Q.13 **Identify the part of the sentence which contains an error.**

In the front room/ of our house/ there's/ two chairs and a sofa.

Ans
- ✔ A. there's
- ✘ B. of our house
- ✘ C. In the front room
- ✘ D. two chairs and a sofa

Question ID : **59445917616**
Status : **Answered**
Chosen Option : **1**

Q.14 **Choose the correct phrase or expression to complete the sentence.**

I have never _____ in the Raj Bhavan, but I hope to very soon.

Ans
- ✘ A. set out
- ✔ B. set foot
- ✘ C. set forth
- ✘ D. set up

Question ID : **59445917628**
Status : **Answered**
Chosen Option : **2**

Q.15 **Choose the correct phrase or expression to complete the sentence.**

I was quite _____ after I heard that we were going to Singapore for a week's holiday.

Ans
- ✘ A. kicked off
- ✘ B. knocked off
- ✔ C. keyed up
- ✘ D. held off

Question ID : **59445917629**
Status : **Answered**
Chosen Option : **1**

Adda247 GET IT ON Google Play

Q.16 Choose the correct spelling from the options given.

Ans
✔ A. temperature
✘ B. tempereicher
✘ C. temparacher
✘ D. tamparechur

Question ID : **59445917626**
Status : **Answered**
Chosen Option : **1**

Q.17 Choose the correct structure to complete the sentence.

Sanjay has been posted in Hyderabad, _____ birthplace.

Ans
✘ A. where it is her
✘ B. there is her
✘ C. where is her
✔ D. which is her

Question ID : **59445917631**
Status : **Answered**
Chosen Option : **4**

Q.18 Choose the word that best replaces the words highlighted in the sentence.

The children in the playschool were playing with one half of a sphere.

Ans
✘ A. a globe
✘ B. a cylinder
✘ C. a sphere
✔ D. a hemisphere

Question ID : **59445917620**
Status : **Answered**
Chosen Option : **4**

Q.19 Complete the sentence with the appropriate word.

After examining the facts in the case, the judge used his _____ to grant bail to the accused.

Ans
✔ A. discretion
✘ B. influence
✘ C. lawyers
✘ D. skills

Question ID : **59445917633**
Status : **Answered**
Chosen Option : **1**

Adda247 GET IT ON Google Play

Q.20 Choose the word that roughly means the same as the word highlighted in the sentence.

Whenever a new movie is released, some people commit the act of illegally copying the film without permission.

Ans

✗ A. copying

✗ B. robbing

✓ C. piracy

✗ D. cheating

Question ID : **59445917623**
Status : **Answered**
Chosen Option : **3**

Adda247

Adda247 GET IT ON Google Play

Comprehension:

Read the passage carefully and answer the questions that follow.

The government has ordered re-examination in the SSLC English II paper in a district.

In a statement in the Assembly on Wednesday, the Education Minister said that the invigilators in seven rooms of a higher secondary school had been given a packet containing the question paper for English II instead of English I on March 22. The mistake had been realized after more than 15 minutes and the question papers were withdrawn and deposited with the paper custodian.

Denying reports the the question papers had been 'leaked', the Minister speculated that the opportunity to make a fast buck out of the situation could have been made use of by some. He said enquiries by his department as well as the CID had revealed that the question papers reportedly 'leaked' and in circulation had nothing in common with the actual question paper.

The government had ordered a re-examination taking into consideration the possibilities of the invigilators remembering some of the questions in the 'leaked' paper.

Two officials have been suspended for the leakage of the exam papers, according to sources. They are the departmental officer and the custodian of the papers, both based at the district headquarters.

SubQuestion No : 21

Q.21 Choose the most appropriate option.

What is the main idea of the passage?

Ans

✗ A. The difficulties faced by students in an examination

✗ B. Suspension of government officials by the minister

✗ C. The Education Minister's press conference

✓ D. The reported leakage of an exam question paper

Question ID : **59445918665**
Status : **Answered**
Chosen Option : **4**

Adda247 GET IT ON Google Play

Comprehension:

Read the passage carefully and answer the questions that follow.

The government has ordered re-examination in the SSLC English II paper in a district.

In a statement in the Assembly on Wednesday, the Education Minister said that the invigilators in seven rooms of a higher secondary school had been given a packet containing the question paper for English II instead of English I on March 22. The mistake had been realized after more than 15 minutes and the question papers were withdrawn and deposited with the paper custodian.

Denying reports the the question papers had been 'leaked', the Minister speculated that the opportunity to make a fast buck out of the situation could have been made use of by some. He said enquiries by his department as well as the CID had revealed that the question papers reportedly 'leaked' and in circulation had nothing in common with the actual question paper.

The government had ordered a re-examination taking into consideration the possibilities of the invigilators remembering some of the questions in the 'leaked' paper.

Two officials have been suspended for the leakage of the exam papers, according to sources. They are the departmental officer and the custodian of the papers, both based at the district headquarters.

SubQuestion No : 22

Q.22 Which of the following is NOT TRUE according to the passage?

Ans

✗ A. The government ordered a reexamination in the subject of the 'leaked' question paper.

✗ B. The minister denied that there was a leakage of question papers.

✓ C. The invigilators of the examination were dismissed from service.

✗ D. Two officials were suspended for the 'leakage' of the question paper.

Question ID : **59445918663**
Status : **Answered**
Chosen Option : **3**

Adda247 GET IT ON Google Play

Comprehension:

Read the passage carefully and answer the questions that follow.

The government has ordered re-examination in the SSLC English II paper in a district.

In a statement in the Assembly on Wednesday, the Education Minister said that the invigilators in seven rooms of a higher secondary school had been given a packet containing the question paper for English II instead of English I on March 22. The mistake had been realized after more than 15 minutes and the question papers were withdrawn and deposited with the paper custodian.

Denying reports the the question papers had been 'leaked', the Minister speculated that the opportunity to make a fast buck out of the situation could have been made use of by some. He said enquiries by his department as well as the CID had revealed that the question papers reportedly 'leaked' and in circulation had nothing in common with the actual question paper.

The government had ordered a re-examination taking into consideration the possibilities of the invigilators remembering some of the questions in the 'leaked' paper.

Two officials have been suspended for the leakage of the exam papers, according to sources. They are the departmental officer and the custodian of the papers, both based at the district headquarters.

SubQuestion No : 23

Q.23 "The Minister speculated that . . ." The word "speculated" is most likely to mean

Ans

✗ A. evaluated

✗ B. judged

✗ C. knew

✓ D. guessed

Question ID : **59445918664**
Status : **Answered**
Chosen Option : **4**

Adda247 GET IT ON Google Play

Comprehension:

Read the passage carefully and answer the questions that follow.

The government has ordered re-examination in the SSLC English II paper in a district.

In a statement in the Assembly on Wednesday, the Education Minister said that the invigilators in seven rooms of a higher secondary school had been given a packet containing the question paper for English II instead of English I on March 22. The mistake had been realized after more than 15 minutes and the question papers were withdrawn and deposited with the paper custodian.

Denying reports the the question papers had been 'leaked', the Minister speculated that the opportunity to make a fast buck out of the situation could have been made use of by some. He said enquiries by his department as well as the CID had revealed that the question papers reportedly 'leaked' and in circulation had nothing in common with the actual question paper.

The government had ordered a re-examination taking into consideration the possibilities of the invigilators remembering some of the questions in the 'leaked' paper.

Two officials have been suspended for the leakage of the exam papers, according to sources. They are the departmental officer and the custodian of the papers, both based at the district headquarters.

SubQuestion No : 24

Q.24 Choose the best option.

How would you describe the overall tone of the passage?

Ans

✗ A. casual

✗ B. funny

✓ C. serious

✗ D. flippant

Question ID : **59445918666**
Status : **Answered**
Chosen Option : **3**

Adda247 GET IT ON Google Play

Comprehension:

Read the passage carefully and answer the questions that follow.

The government has ordered re-examination in the SSLC English II paper in a district.

In a statement in the Assembly on Wednesday, the Education Minister said that the invigilators in seven rooms of a higher secondary school had been given a packet containing the question paper for English II instead of English I on March 22. The mistake had been realized after more than 15 minutes and the question papers were withdrawn and deposited with the paper custodian.

Denying reports the the question papers had been 'leaked', the Minister speculated that the opportunity to make a fast buck out of the situation could have been made use of by some. He said enquiries by his department as well as the CID had revealed that the question papers reportedly 'leaked' and in circulation had nothing in common with the actual question paper.

The government had ordered a re-examination taking into consideration the possibilities of the invigilators remembering some of the questions in the 'leaked' paper.

Two officials have been suspended for the leakage of the exam papers, according to sources. They are the departmental officer and the custodian of the papers, both based at the district headquarters.

SubQuestion No : 25

Q.25 From the news report, including the minister's statement and the CID's report, we may infer that

Ans

✗ A. the CID's report was not based on actual facts.

✓ B. the entire question paper was not actually leaked out.

✗ C. the entire question paper was leaked out but the minister tried to cover it up.

✗ D. the government officials should not have been punished.

Question ID : **59445918667**
Status : **Answered**
Chosen Option : **2**

Section : **Domain Knowledge**

Adda247 GET IT ON Google Play

Q.1 The maximum and minimum speeds of a flywheel are 630 rpm and 600 rpm. Then the coefficient of fluctuation of speed:

Ans
- ✗ A. 0.0476
- ✗ B. 0.0300
- ✓ C. 0.0487
- ✗ D. 0.0500

Question ID : **59445918279**
Status : **Answered**
Chosen Option : **3**

Q.2 A strain gauge oriented in a direction at an angle θ with x-axis, measures:

Ans
- ✗ A. $\varepsilon_x \sin^2\theta + \varepsilon_y \cos^2\theta + \tau_{xy}\cos\theta\sin\theta$
- ✗ B. $\varepsilon_x \cos^2\theta + \varepsilon_y \sin^2\theta + 2\tau_{xy}\cos\theta\sin\theta$
- ✓ C. $\varepsilon_x \cos^2\theta + \varepsilon_y \sin^2\theta + \tau_{xy}\cos\theta\sin\theta$
- ✗ D. $\varepsilon_x \cos^2\theta + \varepsilon_y \sin^2\theta - \tau_{xy}\cos\theta\sin\theta$

Question ID : **59445918270**
Status : **Answered**
Chosen Option : **3**

Q.3 **Heat exchange takes place, in which the product of pressure and volume remains constant, is known as:**

Ans
- ✓ A. Isothermal process
- ✗ B. Hyperbolic process
- ✗ C. Isentropic process
- ✗ D. Adiabatic process

Question ID : **59445918316**
Status : **Answered**
Chosen Option : **1**

Q.4 The efficiency of carnot cycle when it operates between the temperature of 373 and 273 K is:

Ans
- ✓ A. 0.268
- ✗ B. 0.134
- ✗ C. 0.183
- ✗ D. 0.366

Question ID : **59445918312**
Status : **Answered**
Chosen Option : **1**

Adda247 GET IT ON Google Play

Q.5 In a 4-stroke petrol engine, the actual volume of fresh charge admitted is:

Ans
- ✗ A. more than stroke volume
- ✓ B. less than stroke volume
- ✗ C. equal to clearance volume
- ✗ D. equal to stroke volume

Question ID : **59445918324**
Status : **Answered**
Chosen Option : **2**

Q.6 Manganese is added to Carbon steels:

Ans
- ✗ A. Make the steel ductile and good bending qualities
- ✗ B. decrease the elastic deformation
- ✗ C. Raise the yield point
- ✓ D. Make the steel tougher and harder

Question ID : **59445918330**
Status : **Answered**
Chosen Option : **1**

Q.7 Petrol engine carburettors are manufactured by:

Ans
- ✗ A. Shell casting
- ✓ B. Die casting
- ✗ C. Centrifugal casting
- ✗ D. Sand casting

Question ID : **59445918341**
Status : **Answered**
Chosen Option : **1**

Q.8 Torsional-sectional-modulus of a shaft is also called as:

Ans
- ✓ A. Polar modulus
- ✗ B. Torsional rigidity
- ✗ C. Sectional modulus
- ✗ D. Torsion modulus

Question ID : **59445918266**
Status : **Answered**
Chosen Option : **1**

Adda247

Adda247 GET IT ON Google Play

Q.9 In case of Izod test, the specimen is kept as:

Ans
- ✔ A. Cantilever beam
- ✘ B. Overhanging beam
- ✘ C. Fixed ended beam
- ✘ D. Simply supported beam

Question ID : **59445918272**
Status : **Answered**
Chosen Option : **1**

Q.10 Stellite preserve hardness up to a temperature of:

Ans
- ✘ A. 900 °C
- ✘ B. 350 °C
- ✘ C. 500 °C
- ✔ D. 1100 °C

Question ID : **59445918346**
Status : **Answered**
Chosen Option : **2**

Q.11 A thermodynamic open system is one in which:

Ans
- ✘ A. Mass do not cross boundary but energy can
- ✘ B. Neither mass nor energy crosses the boundary
- ✔ C. Both energy and mass cross the boundary
- ✘ D. Mass crosses the boundary but not the energy

Question ID : **59445918309**
Status : **Answered**
Chosen Option : **3**

Q.12 The continuity equation is the result of the application of the following law to the flow field:

Ans
- ✘ A. Newtons second law of motion
- ✘ B. First law of thermodynamics
- ✘ C. Conservation of energy
- ✔ D. Conservation of mass

Question ID : **59445918300**
Status : **Answered**
Chosen Option : **4**

Adda247

Adda247 GET IT ON Google Play

Q.13 Slow plastic deformation of a material under constant stress is:

Ans
- ✗ A. Proof deformation
- ✓ B. Creep
- ✗ C. Gradual deformation
- ✗ D. Fatigue

Question ID : **59445918338**
Status : **Answered**
Chosen Option : **2**

Q.14 A cantilever beam of length 100 mm is subjected an end load of 150 N. If Young's Modulus is 200 GPa and Moment of Inertia is 5000 mm^4, the maximum deflection of this beam is:

Ans
- ✗ A. 0.5 mm
- ✗ B. 5 mm
- ✓ C. 0.05 mm
- ✗ D. 0.01 mm

Question ID : **59445918265**
Status : **Answered**
Chosen Option : **3**

Q.15 In GTAW, the material coated on pure tungsten electrode to enhance its current capacity is:

Ans
- ✗ A. Manganese
- ✗ B. Radium
- ✗ C. Titanium
- ✓ D. Thorium

Question ID : **59445918350**
Status : **Answered**
Chosen Option : **3**

Q.16 A body of specific weight w_1 floats on a liquid of specific weight w_2. Then the ratio of the volume of the object above the liquid to its volume is:

Ans
- ✗ A. $w_1/(w_2 - w_1)$
- ✗ B. $(w_2 - w_1)/w_1$
- ✓ C. $(w_2 - w_1)/w_2$
- ✗ D. $w_2/(w_2 - w_1)$

Question ID : **59445918297**
Status : **Answered**
Chosen Option : **2**

Adda247 GET IT ON Google Play

Q.17 **In an adiabatic process, the work done for a given pair of end sates depends on:**

Ans
- ✔ A. End states only
- ✘ B. Heat transferred
- ✘ C. Value of index n
- ✘ D. Mass of the system

Question ID : **59445918314**
Status : **Answered**
Chosen Option : **1**

Q.18 A pinion rotates at 1200 rpm and transmits a torque of 20 Nm. This pinion of 40 teeth mesh with the other spur gear having 60 teeth. The torque transmitted by the gear is:

Ans
- ✘ A. 20 Nm
- ✘ B. 15 Nm
- ✔ C. 30 Nm
- ✘ D. 40 Nm

Question ID : **59445918278**
Status : **Answered**
Chosen Option : **3**

Q.19 A thin spherical shell of diameter 200 mm is subjected to an internal pressure of 2 MPa, If admissible tensile stress is 40 MPa, then thickness of the shell is:

Ans
- ✘ A. 5 mm
- ✘ B. 2 mm
- ✘ C. 10 mm
- ✔ D. 2.5 mm

Question ID : **59445918289**
Status : **Answered**
Chosen Option : **4**

Q.20 An ideal fluid:

Ans
- ✔ A. has no viscosity and incompressible
- ✘ B. viscous at low temperature
- ✘ C. viscous but incompressible
- ✘ D. is viscous and compressible

Question ID : **59445918294**
Status : **Answered**
Chosen Option : **1**

Adda247

Adda247 GET IT ON Google Play

Q.21 The Heat transfer takes place due to

Ans
- ✗ A. Mass transfer
- ✓ B. Change in Entropy
- ✗ C. Change of temperature
- ✗ D. Change of pressure

Question ID : **59445918317**
Status : **Answered**
Chosen Option : **3**

Q.22 The value of Poison's ratio depends upon:

Ans
- ✓ A. Material of the test specimen
- ✗ B. Nature of load, tensile or compressive
- ✗ C. Dimensions of the test specimen
- ✗ D. Magnitude of load

Question ID : **59445918263**
Status : **Answered**
Chosen Option : **1**

Q.23 Thermal conductivity is the maximum for which substance:

Ans
- ✓ A. Diamond
- ✗ B. Aluminum
- ✗ C. Ice
- ✗ D. Silver

Question ID : **59445918318**
Status : **Answered**
Chosen Option : **1**

Q.24 The Bernoulli Equation for a fluid is concerned with:

Ans
- ✓ A. Conservation of Energy
- ✗ B. Work
- ✗ C. Momentum
- ✗ D. Force

Question ID : **59445918302**
Status : **Answered**
Chosen Option : **3**

Adda247

Adda247 GET IT ON Google Play

Q.25 **In free body diagrams, the Principle of transmissibility states that the force acting on the body is a:**

Ans
- ✗ A. rolling vector
- ✗ B. wedging vector
- ✗ C. unit vector
- ✓ D. sliding vector

Question ID : **59445918257**
Status : **Answered**
Chosen Option : **2**

Q.26 When a body of mass moment of inertia about its axis (I) is rotated about the axis with an angular velocity (ω), then the kinetic energy of rotation is:

Ans
- ✗ A. $0.5\ (I^2\omega)$
- ✓ B. $0.5\ (I\ \omega^2)$
- ✗ C. $I\ \omega^2$
- ✗ D. $2\ (I\ \omega^2)$

Question ID : **59445918260**
Status : **Answered**
Chosen Option : **2**

Q.27 A line joining σ_y (yield strength) on mean stress axis and σ_e (endurance limit) on stress amplitude axis is called as:

Ans
- ✗ A. Gerber line
- ✗ B. Langer line
- ✓ C. Soderberg line
- ✗ D. Goodman line

Question ID : **59445918287**
Status : **Answered**
Chosen Option : **3**

Q.28 A composite bar made of copper and steel is heated to 120 °C from room temperature. If $\alpha_c > \alpha_s$, the stress induced in copper bar is:

Ans
- ✗ A. Tensile stress
- ✓ B. Compressive stress
- ✗ C. Shear stress
- ✗ D. No stress

Question ID : **59445918268**
Status : **Answered**
Chosen Option : **2**

Adda247

Adda247 GET IT ON Google Play

Q.29 The foundry crucible is made with:

Ans
- ✗ A. Steel
- ✓ B. Graphite
- ✗ C. Cast iron
- ✗ D. Lead

Question ID : **59445918332**
Status : **Answered**
Chosen Option : **2**

Q.30 High-speed compression engines operate on:

Ans
- ✗ A. Otto cycle
- ✗ B. Carnot cycle
- ✓ C. Dual cycle
- ✗ D. Diesel cycle

Question ID : **59445918323**
Status : **Answered**
Chosen Option : **1**

Q.31 CNC machines allow the machine operator to set the zero point at any position on the machine table. This feature is called:

Ans
- ✗ A. Machine zero
- ✗ B. fixed zero
- ✓ C. floating zero
- ✗ D. fixed origin

Question ID : **59445918353**
Status : **Answered**
Chosen Option : **2**

Q.32 The tool made of cemented carbide wear out faster at:

Ans
- ✗ A. medium speed
- ✗ B. very fast speed
- ✓ C. slow speed
- ✗ D. fast speed

Question ID : **59445918343**
Status : **Answered**
Chosen Option : **2**

Adda247

Adda247 GET IT ON Google Play

Q.33 One tonne refrigeration machine means:

Ans
✔ A. One tonne of ice melts from 0°C in 24 hours
✘ B. mass of the machine
✘ C. One tonne of water is converted into ice
✘ D. one tonne of refrigerant is used

Question ID : **59445918326**
Status : **Answered**
Chosen Option : **1**

Q.34 A square bar of side 5 mm and 200 mm long, experience an extension of 0.01 mm upon a load of 100 N. Then Young's Modulus of the material is:

Ans
✘ A. 800 MPa
✘ B. 400 MPa
✔ C. 80 GPa
✘ D. 200 GPa

Question ID : **59445918262**
Status : **Answered**
Chosen Option : **3**

Q.35 A rectangular plate 1m wide and 2 m depth is held just below the surface of the water. The total pressure on this lamina is:

Ans
✔ A. 19.62 kN
✘ B. 2 kN
✘ C. 9.81 kN
✘ D. 98.1 kN

Question ID : **59445918296**
Status : **Answered**
Chosen Option : **1**

Q.36 A perfect gas is heated at constant pressure from 30°C till its volume become double. Then the final temperature is:

Ans
✘ A. 60 °C
✘ B. 303 °C
✘ C. 120 °C
✔ D. 333 °C

Question ID : **59445918315**
Status : **Answered**
Chosen Option : **4**

Adda247 GET IT ON Google Play

Q.37 Shear stress concentration factor for coil spring is:

Ans
- ✗ A. (2C)/(2C+1)
- ✗ B. (2C)/(2C-1)
- ✗ C. (2C-1)/(2C)
- ✓ D. (2C+1)/(2C)

Question ID : **59445918293**
Status : **Answered**
Chosen Option : **4**

Q.38 Pick the analytic surface entity from the list.

Ans
- ✗ A. spline surface
- ✗ B. Gordon surface
- ✗ C. coons patches
- ✓ D. ruled surface

Question ID : **59445918355**
Status : **Answered**
Chosen Option : **2**

Q.39 For full annealing of hypereutectoid steel requires temperature 30 °C to 50 °C:

Ans
- ✗ A. below the lower critical temperature
- ✗ B. above the upper critical temperature
- ✗ C. below the upper critical temperature
- ✓ D. above the lower critical temperature

Question ID : **59445918331**
Status : **Answered**
Chosen Option : **2**

Q.40 In forced vibration, the ratio of the maximum displacement to deflection due to static force is:

Ans
- ✓ A. Magnification factor
- ✗ B. Damping factor
- ✗ C. Damping coefficient
- ✗ D. Logarithmic decrement

Question ID : **59445918282**
Status : **Answered**
Chosen Option : **1**

Adda247

Adda247 GET IT ON Google Play

Q.41 According to the kinetic theory of gasses, the absolute zero temperature is attained because of:

Ans
✔ A. Kinetic energy of molecules is zero
✘ B. Specific heat of gas is zero
✘ C. Volume of gas is zero
✘ D. Pressure of gas is zero

Question ID : **59445918311**
Status : **Answered**
Chosen Option : **1**

Q.42 The relative velocity of end B with respect to other end A in a rigid link AB is:

Ans
✔ A. perpendicular to AB
✘ B. parallel to AB
✘ C. inclined to AB
✘ D. along AB

Question ID : **59445918256**
Status : **Answered**
Chosen Option : **1**

Q.43 Oscillations of a floating body are small when the metacentric height is:

Ans
✘ A. Negative
✘ B. very small
✘ C. zero
✔ D. large

Question ID : **59445918298**
Status : **Answered**
Chosen Option : **4**

Q.44 Dimensions of surface tension are:

Ans
✘ A. $ML^{\circ}T^{-1}$
✘ B. MLT^{-2}
✔ C. $ML^{\circ}T^{-2}$
✘ D. $M^{\circ}LT^{-2}$

Question ID : **59445918304**
Status : **Answered**
Chosen Option : **3**

Adda247 GET IT ON Google Play

Q.45 In electric discharge machining, better surface finish is obtained at:

Ans
- ✔ A. high frequency & low discharge current
- ✘ B. high frequency & high discharge current
- ✘ C. low frequency & high discharge current
- ✘ D. low frequency & low discharge current

Question ID : **59445918349**
Status : **Answered**
Chosen Option : **3**

Q.46 A point at which the extension of steel material is faster than the load increment is:

Ans
- ✘ A. Plastic point
- ✘ B. Breaking point
- ✔ C. Yield point
- ✘ D. Ultimate stress point

Question ID : **59445918271**
Status : **Answered**
Chosen Option : **3**

Q.47 A control system that measures certain output process variables and uses these to control speed and feed is called:

Ans
- ✘ A. in-process control
- ✘ B. operator control
- ✔ C. adaptive control
- ✘ D. feed-back control

Question ID : **59445918354**
Status : **Answered**
Chosen Option : **4**

Q.48 Friction factor for laminar flow in a pipe is given by:

Ans
- ✘ A. Re /24
- ✘ B. Re /64
- ✘ C. 16/Re
- ✔ D. 64/Re

Question ID : **59445918299**
Status : **Answered**
Chosen Option : **4**

Adda247 GET IT ON Google Play

Q.49 The vibration of a revolving shaft, at its nodal point is:

Ans
- ✗ A. Double than at the ends
- ✗ B. Maximum
- ✓ C. Zero
- ✗ D. Minimum

Question ID : **59445918286**
Status : **Answered**
Chosen Option : **3**

Q.50 A Wheatstone bridge is used for electrical strain gauges, because it has:

Ans
- ✓ A. high sensitivity
- ✗ B. low sensitivity
- ✗ C. zero sensitivity
- ✗ D. infinite sensitivity

Question ID : **59445918269**
Status : **Answered**
Chosen Option : **1**

Q.51 An imaginary circle on a gear which gives a rolling action, as same as the motion as the actual gear, is called:

Ans
- ✓ A. Pitch circle
- ✗ B. Addendum circle
- ✗ C. Clearance circle
- ✗ D. Dedendum circle

Question ID : **59445918275**
Status : **Answered**
Chosen Option : **1**

Q.52 In a reverted gear train with four gears, two gears P and Q are meshing, Q – R is a compound gear, while R and S are meshing. The modules of P and R are 6 mm and 5 mm respectively. The numbers of teeth in P, Q and R are 24, 36 and 40 respectively. The number of teeth in gear S is:

Ans
- ✗ A. 42
- ✓ B. 32
- ✗ C. 28
- ✗ D. 38

Question ID : **59445918276**
Status : **Answered**
Chosen Option : **2**

Adda247 GET IT ON Google Play

Q.53 **Two cubical castings of the same metal and sizes of 2 cm side and 4 cm side are moulded in green sand. If the smaller casting solidifies in 2 mins, the expected time of solidification of larger casting will be:**

Ans
- ✗ A. 4 mins
- ✗ B. 2 mins
- ✗ C. 16 mins
- ✓ D. 8 mins

Question ID : **59445918347**
Status : **Answered**
Chosen Option : **4**

Q.54 **In a locomotive, the effect of "hammer blow" can be reduced by:**

Ans
- ✓ A. decreasing the speed and having pairs of wheels coupled together
- ✗ B. uncoupling the pairs of wheels
- ✗ C. increasing the speed
- ✗ D. balancing whole of the reciprocating parts

Question ID : **59445918280**
Status : **Answered**
Chosen Option : **1**

Q.55 The carbon content in Tool Steels is:

Ans
- ✗ A. 0.3 to 0.8%
- ✗ B. 0.1 to 0.4%
- ✓ C. 0.8 to 1.5%
- ✗ D. 1.5 to 3.6%

Question ID : **59445918334**
Status : **Answered**
Chosen Option : **3**

Q.56 **Ratio of indicated thermal efficiency to the corresponding air standard cycle efficiency is:**

Ans
- ✗ A. overall efficiency
- ✗ B. net efficiency
- ✗ C. indicated efficiency
- ✓ D. relative efficiency

Question ID : **59445918322**
Status : **Answered**
Chosen Option : **4**

Adda247

Adda247 GET IT ON Google Play

Q.57 In chemical machining, the etch factor is expressed as:

Ans
- ✔ A. Undercut/depth of cut
- ✘ B. tool wear/ Workpiece wear
- ✘ C. Workpiece wear/tool wear
- ✘ D. Depth of cut/ Undercut

Question ID : **59445918351**
Status : **Answered**
Chosen Option : **3**

Q.58 Product of allowable bending stress and sectional modulus is

Ans
- ✘ A. Radius of gyration
- ✘ B. Moment of inertia
- ✔ C. Moment of resistance
- ✘ D. Moment of rigidity

Question ID : **59445918264**
Status : **Answered**
Chosen Option : **3**

Q.59 The specific heat of a gas remains constant at all temperatures and pressures is discussed in:

Ans
- ✘ A. Joule's Law
- ✔ B. Regnault's Law
- ✘ C. Charles' Law
- ✘ D. Boyle's Law

Question ID : **59445918313**
Status : **Answered**
Chosen Option : **1**

Q.60 A constituent makes the steel soft and less strength:

Ans
- ✘ A. Cementite
- ✔ B. Ferrite
- ✘ C. Pearlite
- ✘ D. Austenite

Question ID : **59445918333**
Status : **Answered**
Chosen Option : **2**

Adda247

Adda247 GET IT ON Google Play

Q.61 Which one of the dimensionless number is significant when studying surface tension phenomena in a flow problem?

Ans
- ✗ A. Mach number
- ✓ B. Weber number
- ✗ C. Euler number
- ✗ D. Froude number

Question ID : **59445918320**
Status : **Answered**
Chosen Option : **2**

Q.62 The pressure of fluid due to hammer blow is proportional to:

Ans
- ✗ A. Inversely to density of fluid
- ✗ B. Inversely to √(density) of fluid
- ✓ C. Directly to √(density) of fluid
- ✗ D. Directly to density of fluid

Question ID : **59445918305**
Status : **Answered**
Chosen Option : **3**

Q.63 The Notch sensitivity (q) is determined by the equation in terms of where K_f = fatigue stress concentration factor and K_t = theoretical stress concentration factor is:

Ans
- ✗ A. $(K_f + 1)/(K_t - 1)$
- ✗ B. $(K_f - 1)(K_t - 1)$
- ✓ C. $(K_f - 1)/(K_t - 1)$
- ✗ D. $(K_f + 1)/(K_t + 1)$

Question ID : **59445918288**
Status : **Answered**
Chosen Option : **3**

Q.64 Vibrations of transient in nature occurs in:

Ans
- ✗ A. Undamped vibrations
- ✗ B. Transverse vibrations
- ✓ C. Damped vibrations
- ✗ D. Torsional vibrations

Question ID : **59445918281**
Status : **Answered**
Chosen Option : **3**

Adda247

Adda247 GET IT ON Google Play

Q.65 The product of Kinematic Viscosity and mass density is:

Ans
- ✗ A. Specific viscosity
- ✗ B. Coefficient of Viscosity
- ✓ C. absolute viscosity
- ✗ D. Viscosity index

Question ID : **59445918301**
Status : **Answered**
Chosen Option : **2**

Q.66 Spherical metal powders are produced by:

Ans
- ✓ A. Automization
- ✗ B. Reduction
- ✗ C. Oxidation
- ✗ D. Electrolytic process

Question ID : **59445918339**
Status : **Answered**
Chosen Option : **1**

Q.67 Side rake angle of a single point cutting tool is the angle:

Ans
- ✗ A. by which the face of the tool is inclined towards back
- ✗ B. between the surface of the flank below the point and a line drawn from the point perpendicular to the base
- ✗ C. between the surface of the flank below the point and a plane at right angles to the centre line of the point of the tool
- ✓ D. by which the face of the tool is inclined sideways

Question ID : **59445918342**
Status : **Answered**
Chosen Option : **4**

Q.68 In elastic collisions of bodies:

Ans
- ✗ A. neither momentum of the colliding bodies nor the total kinetic energy are recoverable.
- ✗ B. only the total momentum of the colliding objects is conserved.
- ✓ C. both of the momentum and total kinetic energy are conserved.
- ✗ D. only the total kinetic energy is conserved.

Question ID : **59445918258**
Status : **Answered**
Chosen Option : **3**

Adda247 GET IT ON Google Play

Q.69 **The phase difference between transmitted and disturbing force for a negative isolation factor is:**

Ans
- ✗ A. 120°
- ✗ B. 90°
- ✗ C. 45°
- ✓ D. 180°

Question ID : **59445918285**
Status : **Answered**
Chosen Option : **4**

Q.70 The vibration isolation for a forced vibration system is possible, when:

Ans
- ✗ A. $\omega/\omega_n < 1$
- ✓ B. $\omega/\omega_n > 2^{0.5}$
- ✗ C. $\omega/\omega_n < 2^{0.5}$
- ✗ D. $\omega/\omega_n = 1$

Question ID : **59445918283**
Status : **Answered**
Chosen Option : **3**

Q.71 A body of mass 100 kg with natural frequency 10 rad/sec has a critical damping:

Ans
- ✓ A. 2000 N/m/sec
- ✗ B. 1000 N/m/sec
- ✗ C. 3142 N/m/sec
- ✗ D. 10 N/m/sec

Question ID : **59445918284**
Status : **Answered**
Chosen Option : **1**

Q.72 **The theoretical velocity of jet at vena contracta in terms of Head of water is:**

Ans
- ✗ A. $\sqrt{2(gh)}$
- ✗ B. 2gh
- ✗ C. $\sqrt{(2g)h}$
- ✓ D. $\sqrt{(2gh)}$

Question ID : **59445918303**
Status : **Answered**
Chosen Option : **4**

Adda247 GET IT ON Google Play

Q.73 Atmospheric pressure head is equal to:

Ans
- ✗ A. Zero m of water
- ✓ B. 10.3 m of water
- ✗ C. 8 m of water
- ✗ D. 2.5 m of water

Question ID : **59445918295**
Status : **Answered**
Chosen Option : **2**

Q.74 In a pair of spur gear with external involute profile, the interference of tooth can be minimized by:

Ans
- ✗ A. Decreasing pressure angle
- ✓ B. Increasing number of gear teeth
- ✗ C. Decreasing module
- ✗ D. Decreasing center distance between gear pair

Question ID : **59445918277**
Status : **Answered**
Chosen Option : **2**

Q.75 In the relation $VT^n = C$, the value of n for carbide tools is:

Ans
- ✓ A. 0.20 to 0.25
- ✗ B. 0.25 to 0.40
- ✗ C. 0.40 to 0.55
- ✗ D. 0.1 to 0.2

Question ID : **59445918344**
Status : **Answered**
Chosen Option : **3**

Q.76 In deep drawing of sheets, the value of limiting draw ratio depends on:

Ans
- ✓ A. thickness of a sheet
- ✗ B. type of press used
- ✗ C. percentage elongation of sheet metal
- ✗ D. yield strength of sheet metal

Question ID : **59445918348**
Status : **Answered**
Chosen Option : **4**

Adda247 GET IT ON Google Play

Q.77 The type of reamer used for reaming operation in a blind hole is:

Ans
- ✗ A. No reaming possible
- ✗ B. left-hand spiral fluted reamer
- ✓ C. right-hand spiral fluted reamer
- ✗ D. straight fluted reamer

Question ID : **59445918345**
Status : **Answered**
Chosen Option : **3**

Q.78 A shaft is subjected to a bending moment 3 kNmm and twisting moment 4 kNmm, then equivalent twisting is:

Ans
- ✗ A. 7
- ✗ B. 1
- ✗ C. 25
- ✓ D. 5

Question ID : **59445918290**
Status : **Answered**
Chosen Option : **4**

Q.79 Two walls of the same thickness and cross-sectional area have thermal conductivities in the ratio 1 : 2. If the ratio of temperature drop across the two walls is 2 : 3, what is the ratio of heat flow?

Ans
- ✗ A. 1 : 2
- ✗ B. 2 : 1
- ✓ C. 1 : 3
- ✗ D. 3 : 1

Question ID : **59445918321**
Status : **Answered**
Chosen Option : **3**

Q.80 The lowest temperature occur in vapour compression cycle is:

Ans
- ✓ A. Evaporator
- ✗ B. Compressor
- ✗ C. Expansion valve
- ✗ D. Condenser

Question ID : **59445918329**
Status : **Answered**
Chosen Option : **1**

Adda247 GET IT ON Google Play

Q.81 The velocity parameters within the given fields are same when:

Ans
- ✗ A. Nusselt number are different
- ✗ B. Nusselt number are same
- ✗ C. Reynolds number are different
- ✓ D. Reynolds number are same

Question ID : **59445918319**
Status : **Answered**
Chosen Option : **4**

Q.82 The angle of twist for the equivalent bar to spring is given by:

Ans
- ✗ A. $6PDN/Gd^3$
- ✗ B. $8PD^2N/Gd^4$
- ✓ C. $16PD^2N/Gd^4$
- ✗ D. $4PD^2N/Gd^4$

Question ID : **59445918292**
Status : **Answered**
Chosen Option : **2**

Q.83 The position of a particle which is confined to move along a straight line is $S = 4t^3 - 32t + 100$, where S is measured in meters and t in seconds. The time required for the particle to reach a velocity of 76 m/s from its initial condition at t = 0 is:

Ans
- ✓ A. 3 sec
- ✗ B. 9 sec
- ✗ C. 12 Sec
- ✗ D. 4 sec

Question ID : **59445918259**
Status : **Answered**
Chosen Option : **1**

Q.84 Cast iron pipes are manufactured by:

Ans
- ✗ A. Die casting method
- ✓ B. Centrifugal casting method
- ✗ C. Lost wax method
- ✗ D. Sand casting method

Question ID : **59445918340**
Status : **Answered**
Chosen Option : **2**

Adda247

Adda247 GET IT ON Google Play

Q.85 The α iron has a crystal structure:

Ans
- ✗ A. Close packed hexagonal
- ✗ B. Face centered cubic
- ✗ C. Simple Cubic
- ✓ D. Body-centred cubic

Question ID : **59445918336**
Status : **Answered**
Chosen Option : **4**

Q.86 One Ton refrigeration is equal to:

Ans
- ✓ A. 3.51 kW
- ✗ B. 4.74 kW
- ✗ C. 7.12 HP
- ✗ D. 1.0 kW

Question ID : **59445918328**
Status : **Answered**
Chosen Option : **1**

Q.87 Euler's dimensionless number relates the following:

Ans
- ✓ A. Pressure force and inertial force
- ✗ B. Viscous force and inertial force
- ✗ C. Inertial force and gravity force
- ✗ D. Viscous force and buoyancy force

Question ID : **59445918306**
Status : **Answered**
Chosen Option : **1**

Q.88 For power measurement, the following dynamometer is used when the speed is high and the viscous force is small:

Ans
- ✗ A. Froude water vortex dynamometer
- ✓ B. Telsa fluid friction dynamometer
- ✗ C. Amsler dynamometer
- ✗ D. Rope brake dynamometer

Question ID : **59445918291**
Status : **Answered**
Chosen Option : **4**

Adda247 GET IT ON Google Play

Q.89 **For a Mild Steel, the Engineering stress-strain curve and True stress-strain curve are looks similar up to:**

Ans
- ✗ A. Proportional limit
- ✗ B. Ultimate strength point
- ✗ C. Elastic limit
- ✓ D. Yield point

Question ID : **59445918261**
Status : **Answered**
Chosen Option : **3**

Q.90 A barometer reads 765 mm of Hg. The atmospheric pressure is:

Ans
- ✗ A. 0.51 bar
- ✗ B. 7.65 bar
- ✗ C. 3.82 bar
- ✓ D. 1.02 bar

Question ID : **59445918310**
Status : **Answered**
Chosen Option : **4**

Q.91 **When a fluid flows through various cross-sections, the Cavitation occurs because of:**

Ans
- ✗ A. High pressure
- ✗ B. Low viscosity
- ✗ C. High velocity
- ✓ D. Low pressure

Question ID : **59445918308**
Status : **Answered**
Chosen Option : **4**

Q.92 **Knock in a diesel engine occurs due to:**

Ans
- ✓ A. instantaneous burning of the first part of the charge
- ✗ B. reduction of delay period
- ✗ C. instantaneous auto ignition of last part of charge
- ✗ D. delayed burning of the first part of the charge

Question ID : **59445918325**
Status : **Answered**
Chosen Option : **3**

Adda247

Adda247 GET IT ON Google Play

Q.93 A circular disc is rolling on a straight path, then the instantaneous centre of rotation is at:

Ans
- ✗ A. the centre of the disc
- ✗ B. Infinity
- ✓ C. their point of contact
- ✗ D. the centre of gravity of the disc

Question ID : **59445918273**
Status : **Answered**
Chosen Option : **3**

Q.94 The boiling point of Refrigerant R-32 is:

Ans
- ✗ A. -10 °C
- ✓ B. -52 °C
- ✗ C. -43 °C
- ✗ D. -76 °C

Question ID : **59445918327**
Status : **Answered**
Chosen Option : **2**

Q.95 When a material solidify due to latent heat of fusion is known as:

Ans
- ✗ A. Thermometry
- ✗ B. Supercooling
- ✗ C. Undercooling
- ✓ D. Thermal arrest

Question ID : **59445918335**
Status : **Answered**
Chosen Option : **3**

Q.96 A column has an effective length twice the actual length, then the ends of column are:

Ans
- ✗ A. hinged at both the ends
- ✓ B. fixed at one end and free at the other end
- ✗ C. fixed at one end and hinged at the other end
- ✗ D. fixed at both the ends

Question ID : **59445918267**
Status : **Answered**
Chosen Option : **2**

Adda247

Adda247 GET IT ON Google Play

Q.97 Which of the following mechanism has Coriolis component?

Ans
- ✗ A. Four bar chains
- ✗ B. Slider crank mechanism
- ✓ C. Quick return motion mechanisms
- ✗ D. Gnome engine

Question ID : **59445918274**
Status : **Answered**
Chosen Option : **3**

Q.98 A pipe 500 mm in diameter is 981 m long. It delivers water at a velocity of 2 m/s. The loss of head when f = 0.008 is

Ans
- ✗ A. 20.2 m
- ✓ B. 12.8 m
- ✗ C. 6.4 m
- ✗ D. 35.6 m

Question ID : **59445918307**
Status : **Answered**
Chosen Option : **2**

Q.99 In carbon dioxide moulding process, the binder used is:

Ans
- ✓ A. Sodium silicate
- ✗ B. Sodium bentonite
- ✗ C. Phenol formaldehyde
- ✗ D. Calcium bentonite

Question ID : **59445918352**
Status : **Answered**
Chosen Option : **1**

Q.100 Austempering heat treatment process is practised to improve:

Ans
- ✗ A. brittleness
- ✗ B. hardness
- ✓ C. toughness
- ✗ D. ductility

Question ID : **59445918337**
Status : **Answered**
Chosen Option : **3**

Adda247